Assignment-5

Subject-Maths

Class-1 Ms. Manjyot Kaur

Name_____ Date: 28 April 2020

Topic- Number on Spike Abacus

An Abacus is used to count. It has spikes. We put beads in it.

One bead in the ones place stands for 1 one.

One bead in the tens place stands for 1 ten.

15 has 1 ten and 5 ones.

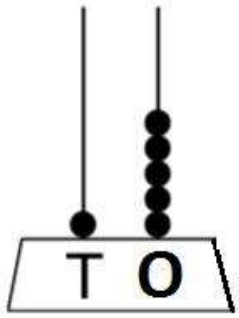

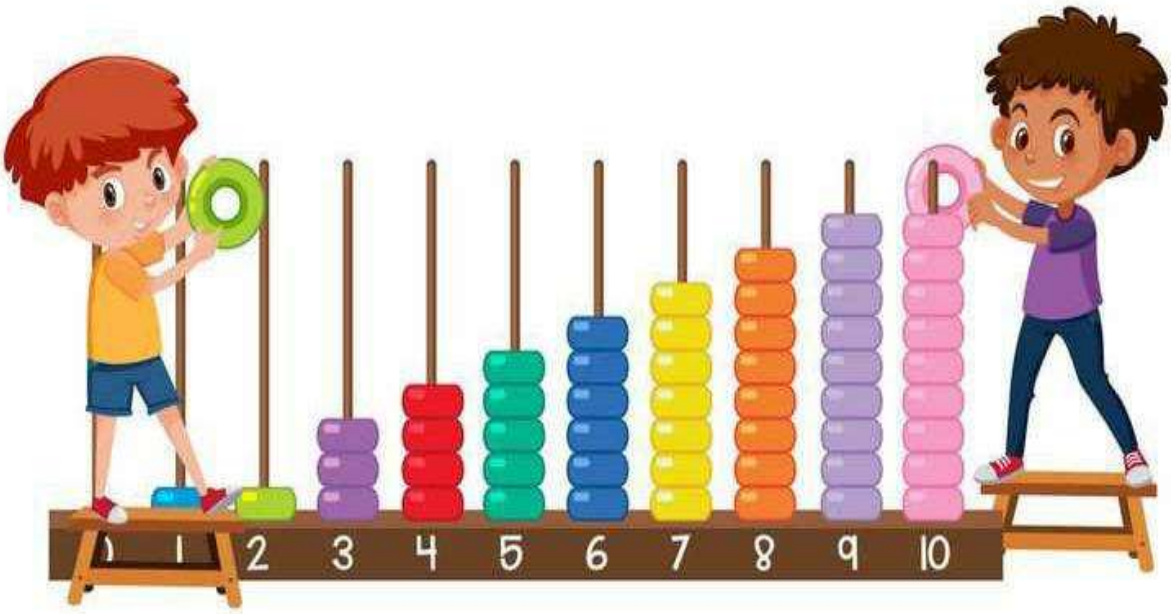

We show 15 on an abacus as →

Q1.

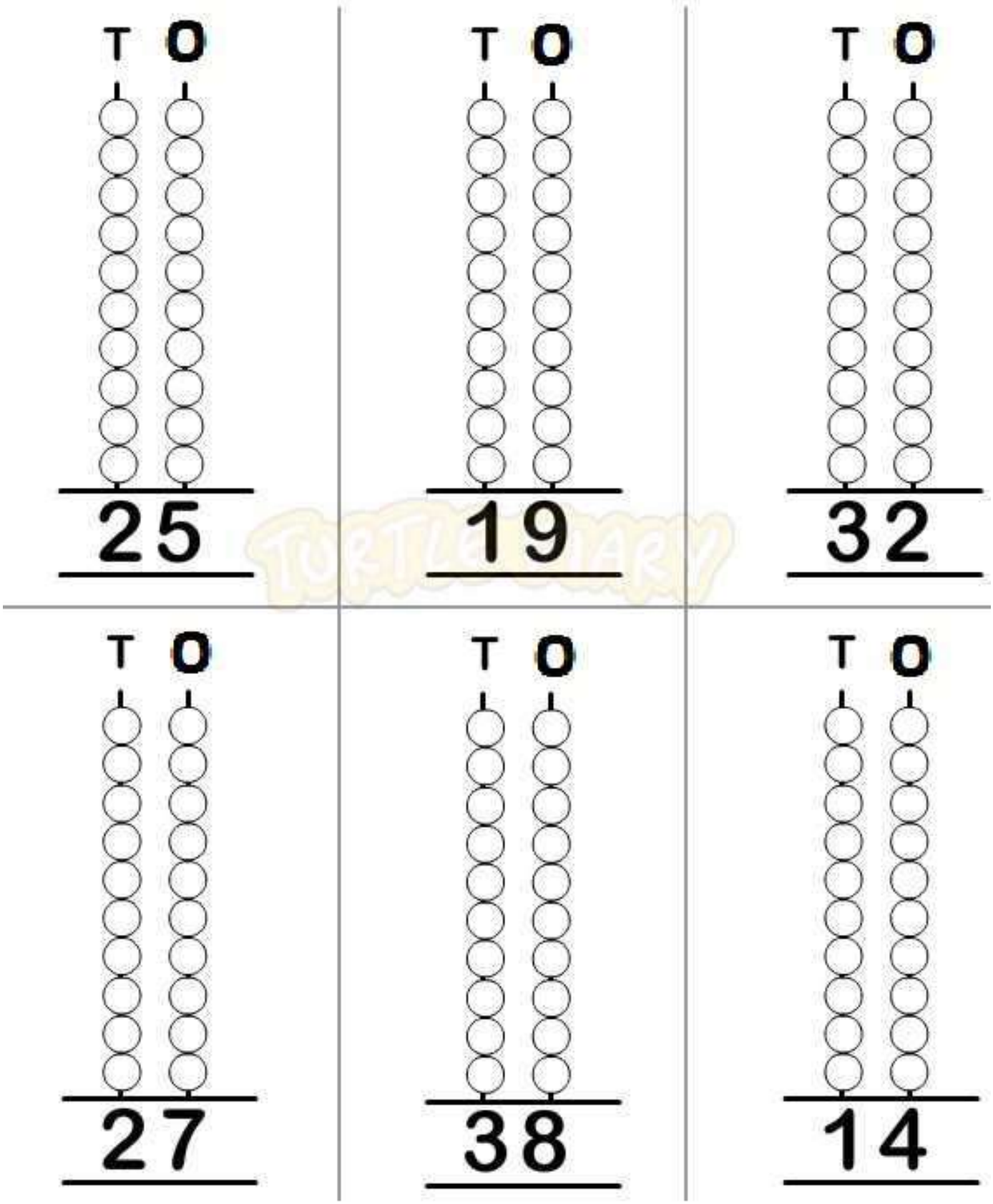

Colour the beads of the abacus to show the given number.

Q2.

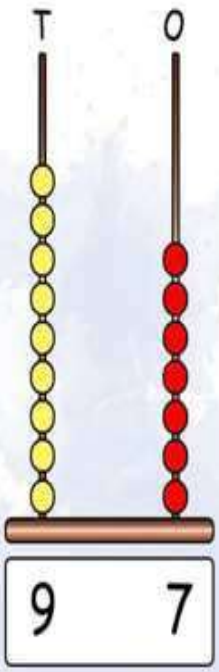

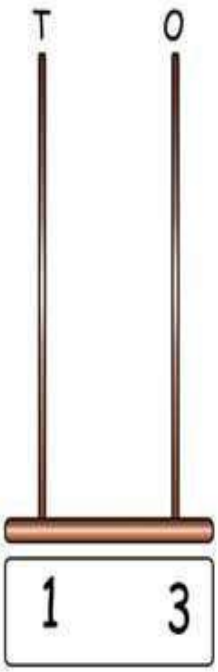

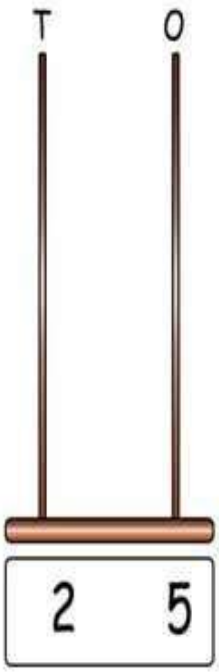

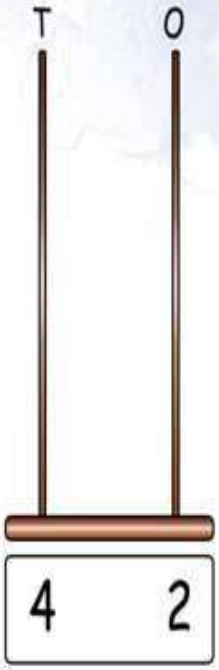

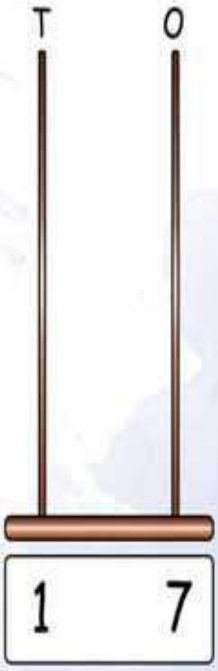

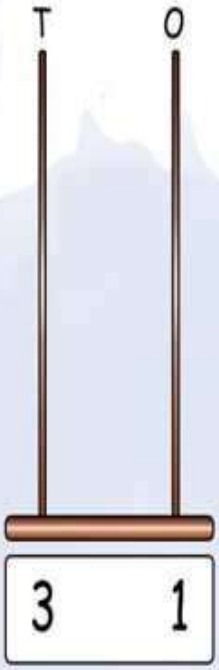

Draw the beads on the Abacus for given numbers. First one has been done for you.

Assignment-5 (HW)

Subject-Maths

Class-1 **Ms. Manjyot Kaur**

Name_____ **Date: 28 April 2020**

Q1.

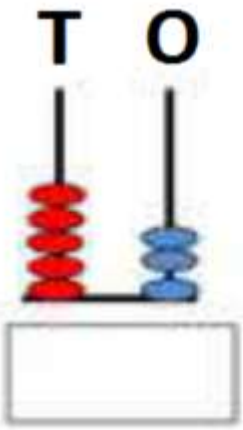

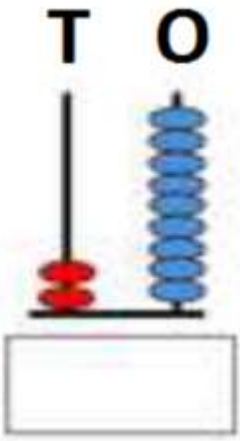

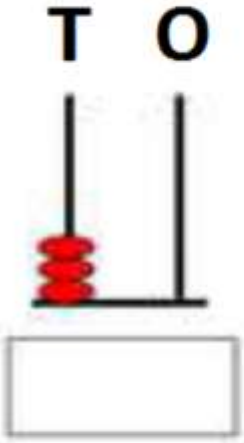

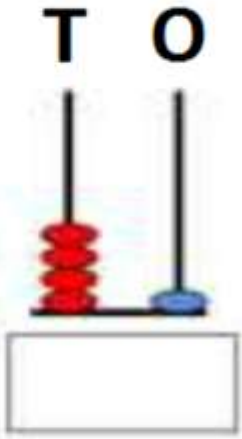

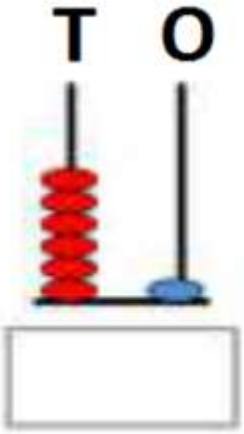

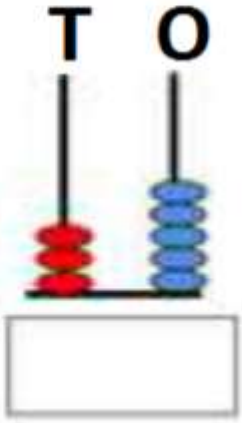

Count the beads and write the number in the given boxes.

Q2.

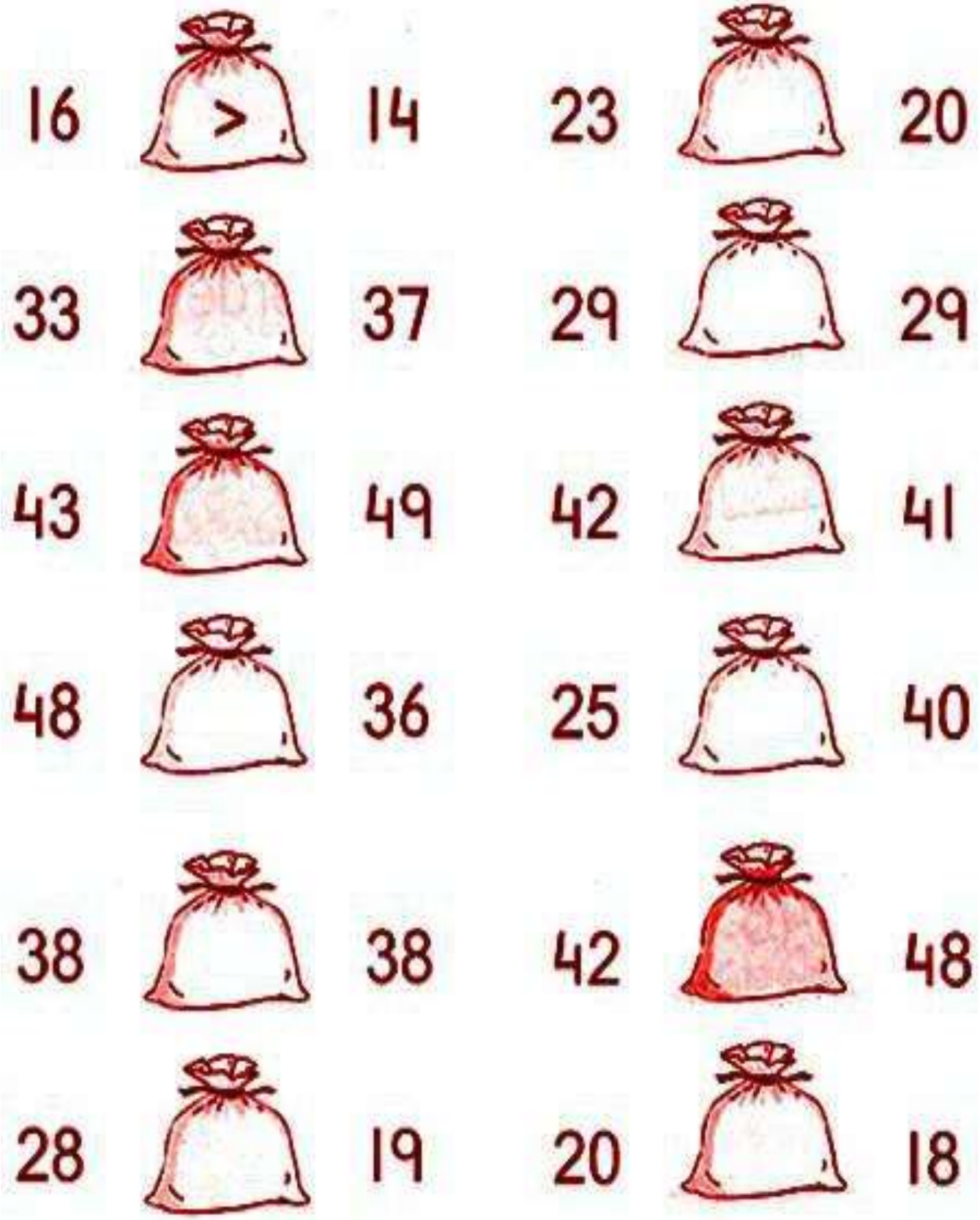

Fill in the blanks using > or < or =.